Unit 5 Section 1 Lesson 1: Nature's Bug Zappers

Handout 1 Dragonflies vs. Mosquitoes

Name _____

1.

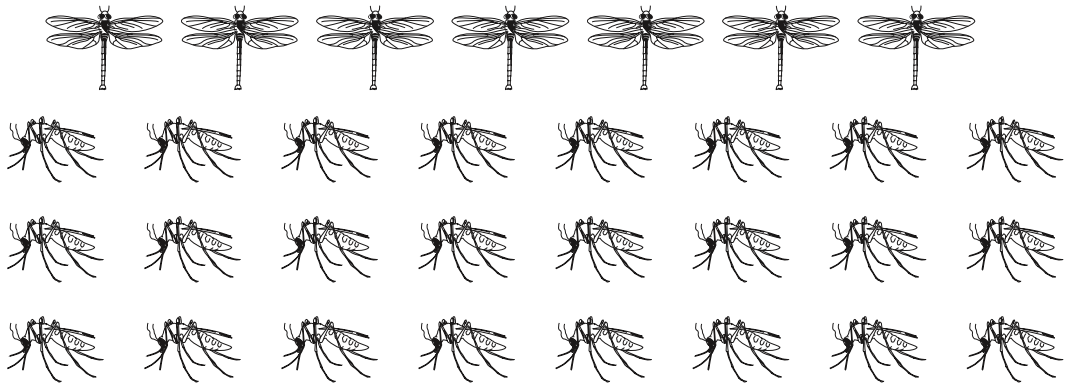

Each dragonfly can eat 3 mosquitoes. Put an X on the mosquitoes these dragonflies will eat!

How many mosquitoes were eaten?_____ How many mosquitoes are left? _____

2. If each mosquito left produces 5 more mosquitoes, how many mosquitoes will there be?

_____

3. Will the dragonflies be able to eat the remaining mosquitoes? _____

4.

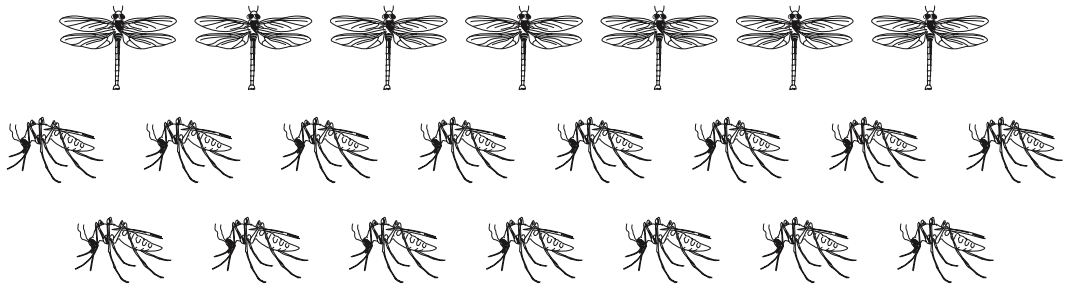

Insecticides kill 4 dragonflies! X them out! Put an X on the mosquitoes to show how many mosquitoes can be eaten by the remaining dragonflies!

5. Can the dragonflies eat all the mosquitoes? _____

6. If each mosquito left produces 5 more mosquitoes, how many mosquitoes will there be?

_____

Unit 5 Section 1 Lesson 1: Nature's Bug Zappers

Handout 1 Dragonflies vs. Mosquitoes

7. Draw the new number of mosquitoes!

8. There are 3 dragonflies left. They each have 2 babies. Draw them.

9. Show how many mosquitoes they eat. Put an X on the mosquitoes you drew in #7.

   How many mosquitoes were eaten by dragonflies? _____

10. Are the dragonflies controlling the mosquitoes? _____

11. What will happen if chemicals are used to control mosquitoes but kill dragonflies as well as the targeted pest, mosquitoes?

_____

A 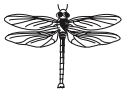 eats 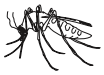 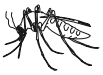 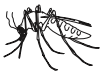 and has 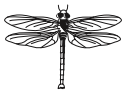 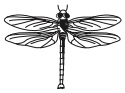 offspring,

but a 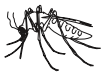 not eaten can have 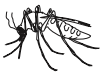 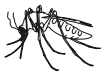 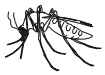 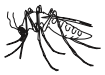 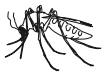 offspring.

Therefore, chemicals that kill a 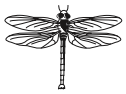 upset the balance of predator and prey in favor of the 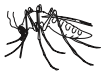 ! !

Unit 5 Section 1 Lesson 1: Nature's Bug Zappers

Answer Key Dragonflies vs. Mosquitoes

1.

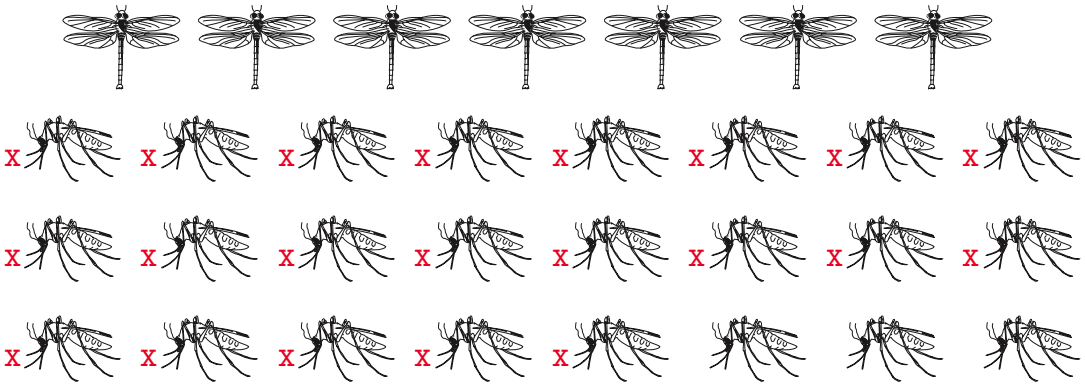

Each dragonfly can eat 3 mosquitoes. Put an X on the mosquitoes these dragonflies will eat!

How many mosquitoes were eaten? 21 How many mosquitoes are left? 3

2. If each mosquito left produces 5 more mosquitoes, how many mosquitoes will there be? (3x5=15)

3. Will the dragonflies be able to eat the remaining mosquitoes? YES

4.

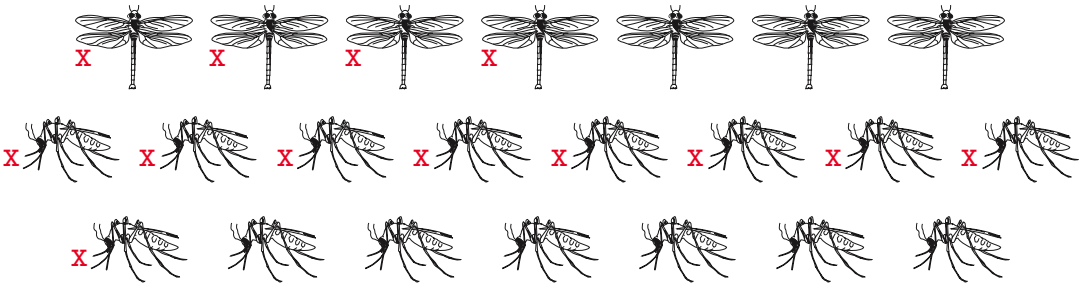

Insecticides kill 4 dragonflies! X them out! Put an X on the mosquitoes to show how many mosquitoes can be eaten by the remaining dragonflies!

5. Can the dragonflies eat all the mosquitoes? NO

6. If each mosquito left produces 5 more mosquitoes, how many mosquitoes will there be? 30 (6x5= 30)

Unit 5 Section 1 Lesson 1: Nature's Bug Zappers

Answer Key Dragonflies vs. Mosquitoes

7.

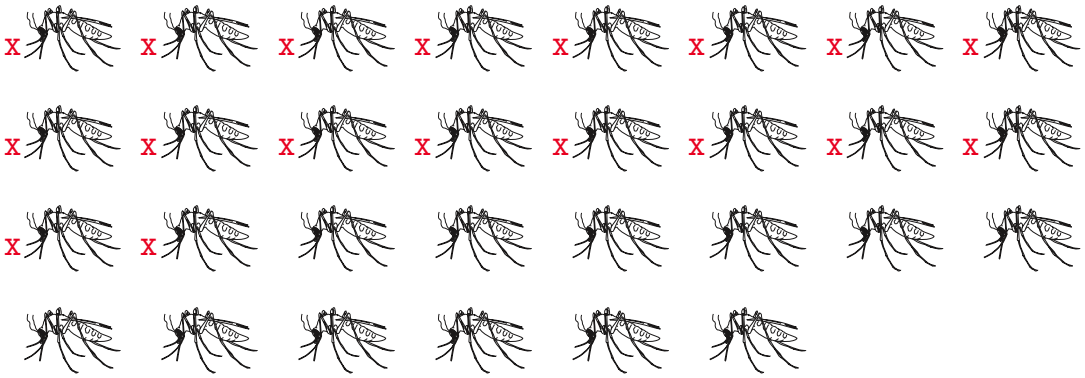

Draw the new number of mosquitoes! 30

8.

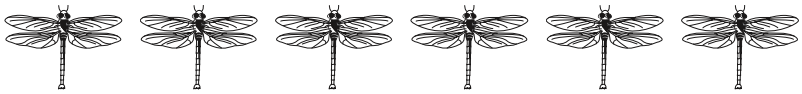

There are 3 dragonflies left. They each have 2 babies. Draw them. 6

9. Show how many mosquitoes they eat. Put an X on the mosquitoes you drew in #7.
   How many mosquitoes were eaten by dragonflies? 18

10. Are the dragonflies controlling the mosquitoes? NO (of the 30 mosquitoes, 18 were eaten, leaving 12 to produce 12 x 5 = 60 more mosquitoes!)

11. What will happen if chemicals are used to control mosquitoes but kill dragonflies as well as the targeted pest, mosquitoes? (The mosquito population will grow.)

A 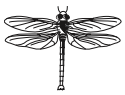 eats 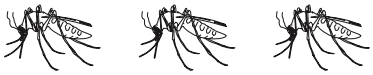 and has 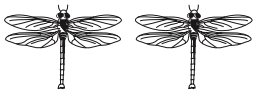 offspring,

but a 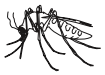 not eaten can have 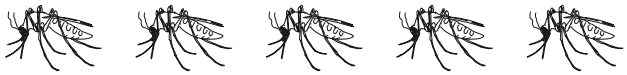 offspring.

Therefore, chemicals that kill a 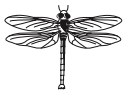 upset the balance of predator and prey in favor

of the 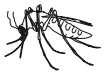 ! !